Date : Name : Grade :

Color the fraction circle

$\frac{1}{5}$ =

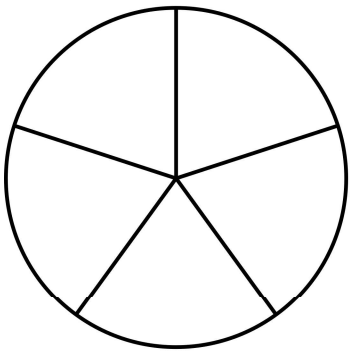

$\frac{2}{4}$ =

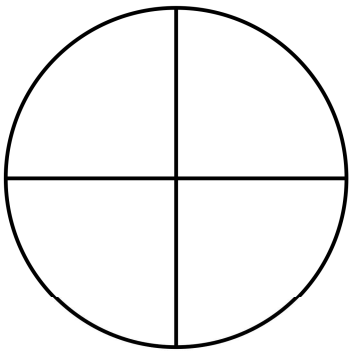

$\frac{1}{3}$ =

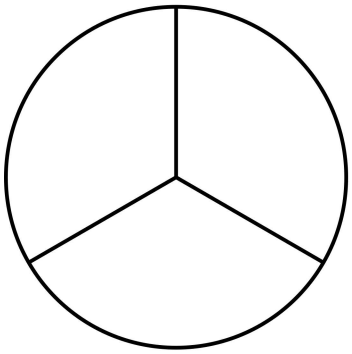

$\frac{1}{2}$ =

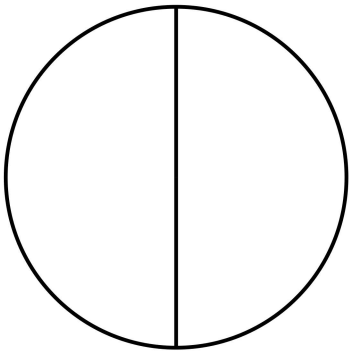

$\frac{3}{8}$ =

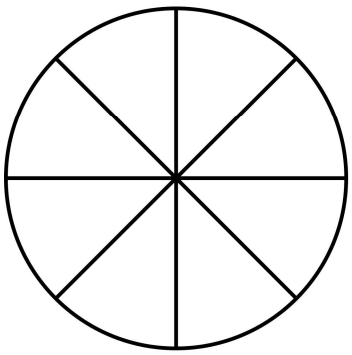

$\frac{6}{7}$ =

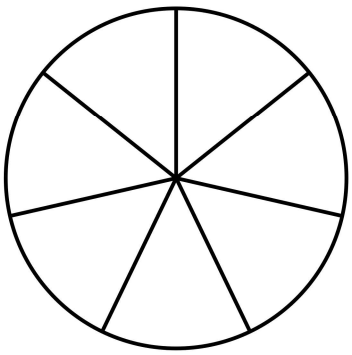

$\frac{6}{8}$ =

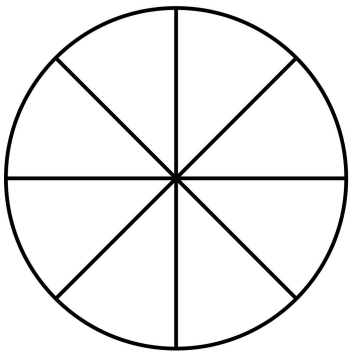

$\frac{2}{3}$ =

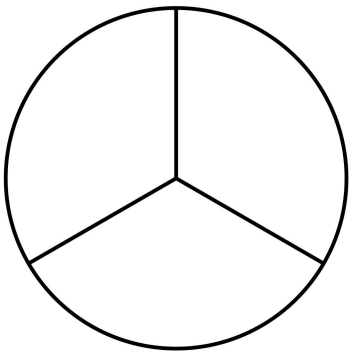