Date : Name : Grade :

Color the fraction circle

$\frac{1}{2}$ =

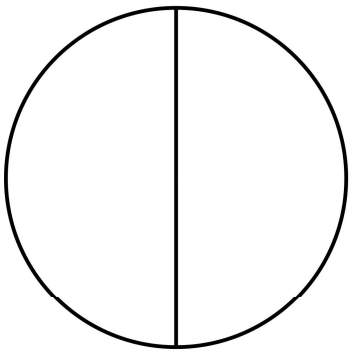

$\frac{1}{3}$ =

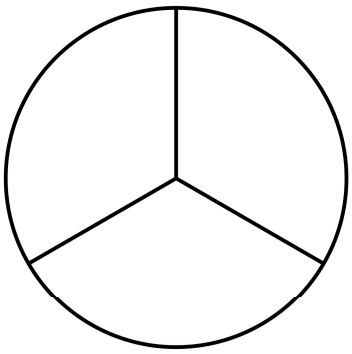

$\frac{1}{4}$ =

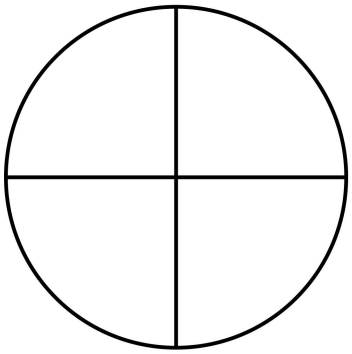

$\frac{1}{5}$ =

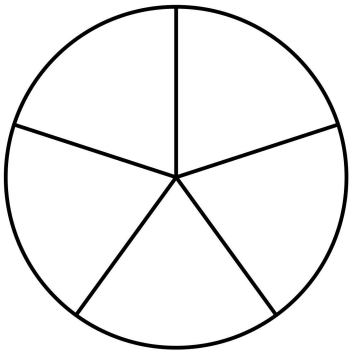

$\frac{1}{6}$ =

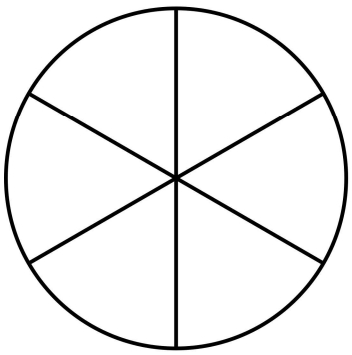

$\frac{1}{7}$ =

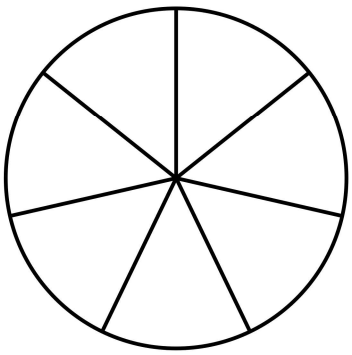

$\frac{1}{8}$ =

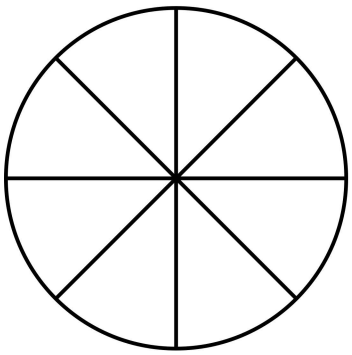

$\frac{1}{9}$ =

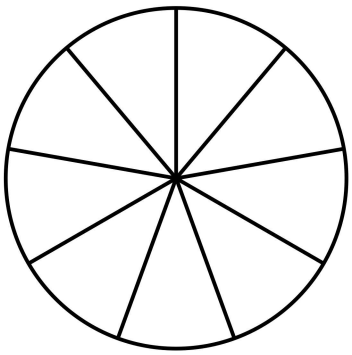